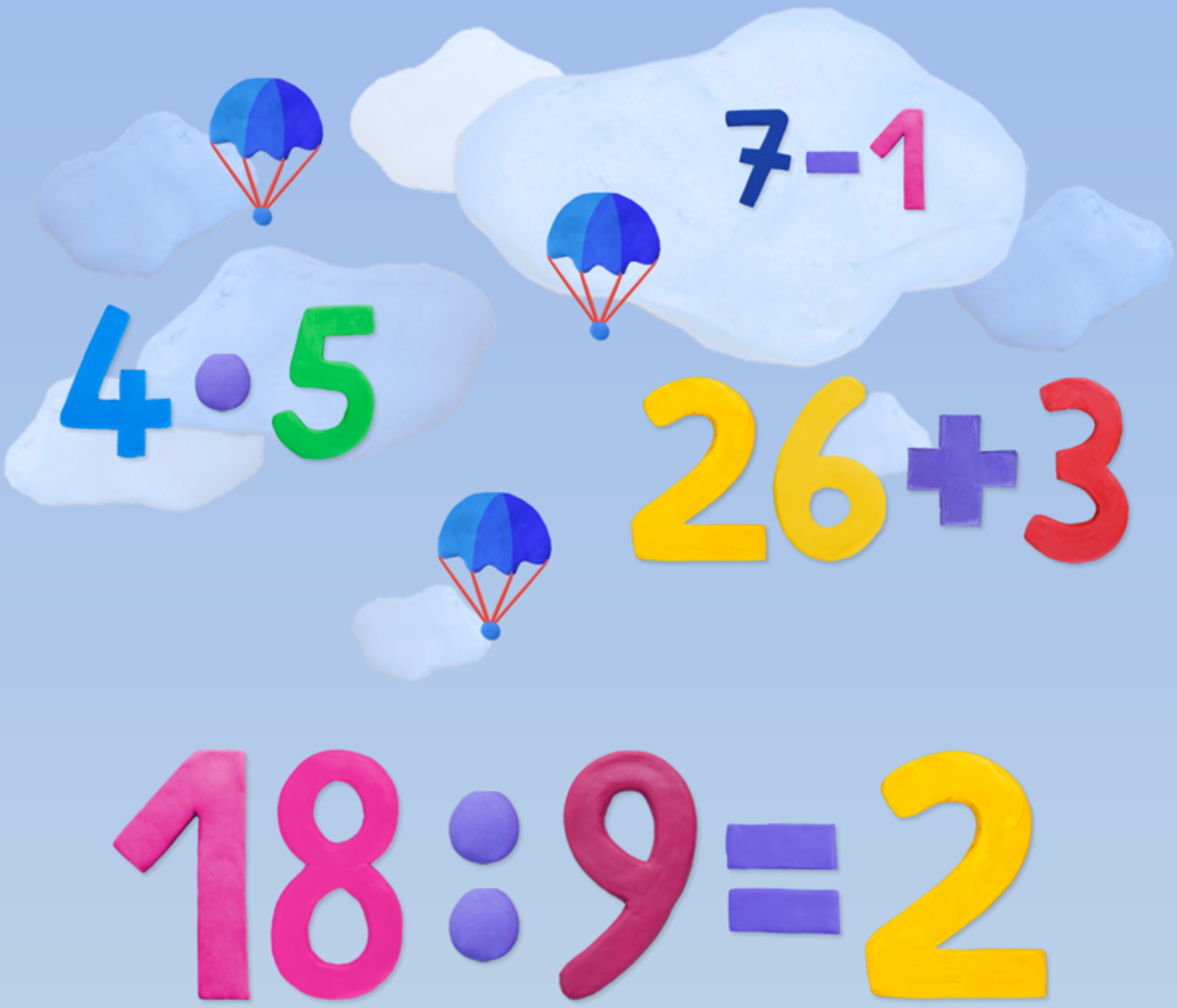

Kopfrechnen

Mathe mit Fallschirm

© 2013 Planet Bildung GbR

Punkte: 57

Level: 3

Zeit: 151 s

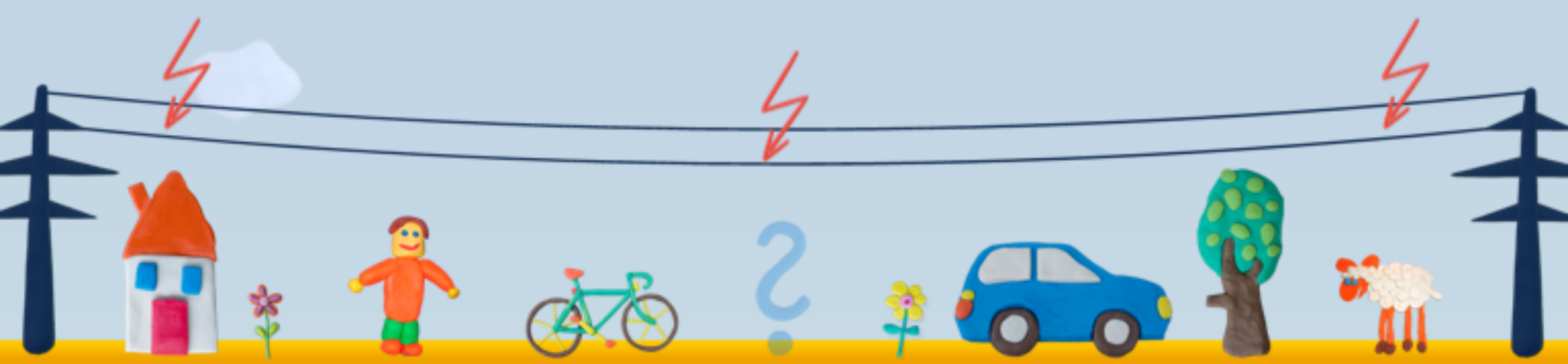

31+34=?

14+29=?

+/- 0 1 2 3 4 5 6 7 8 9 ← ✕

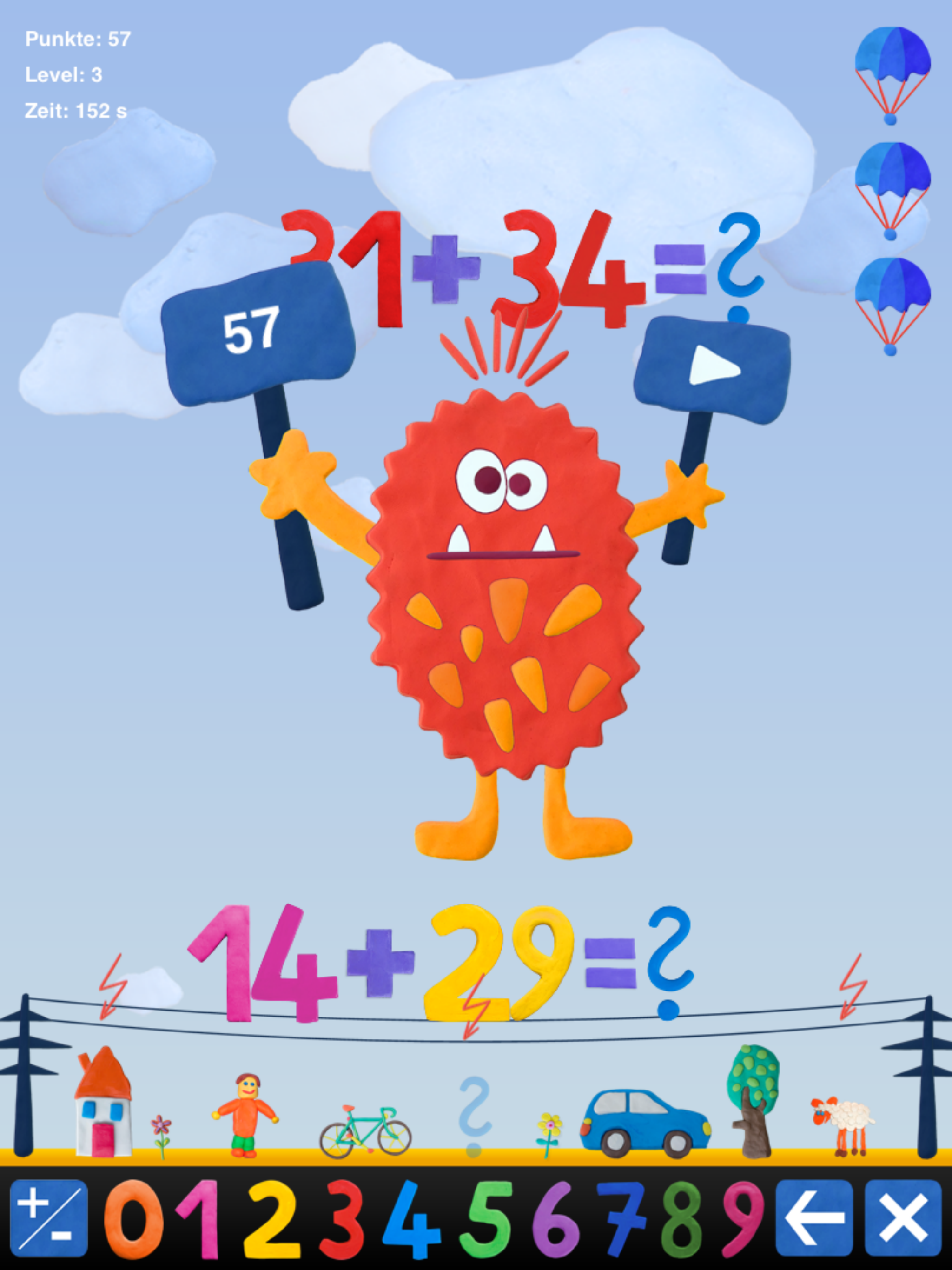

Punkte: 57

Level: 3

Zeit: 152 s

Punkte: 2

Level: 1

Zeit: 18 s

5+4=?

2+9=?

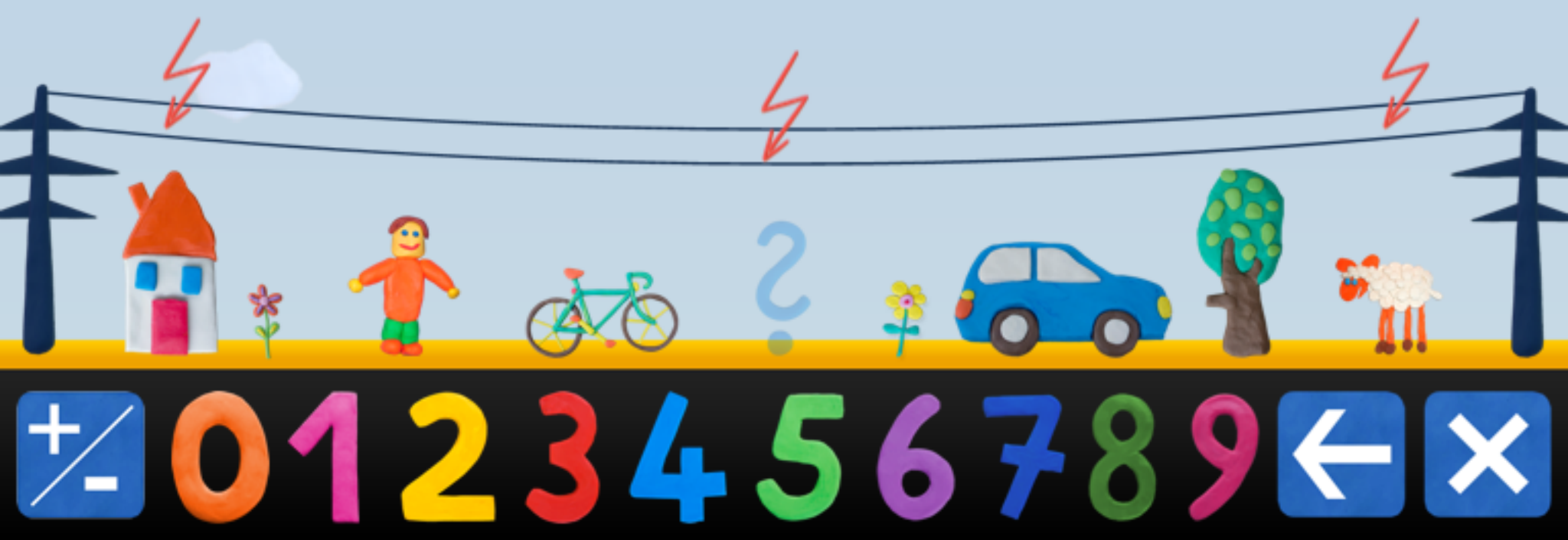

+/- 0 1 2 3 4 5 6 7 8 9 ← ×

Punkte: 8

Level: 1

Zeit: 39 s

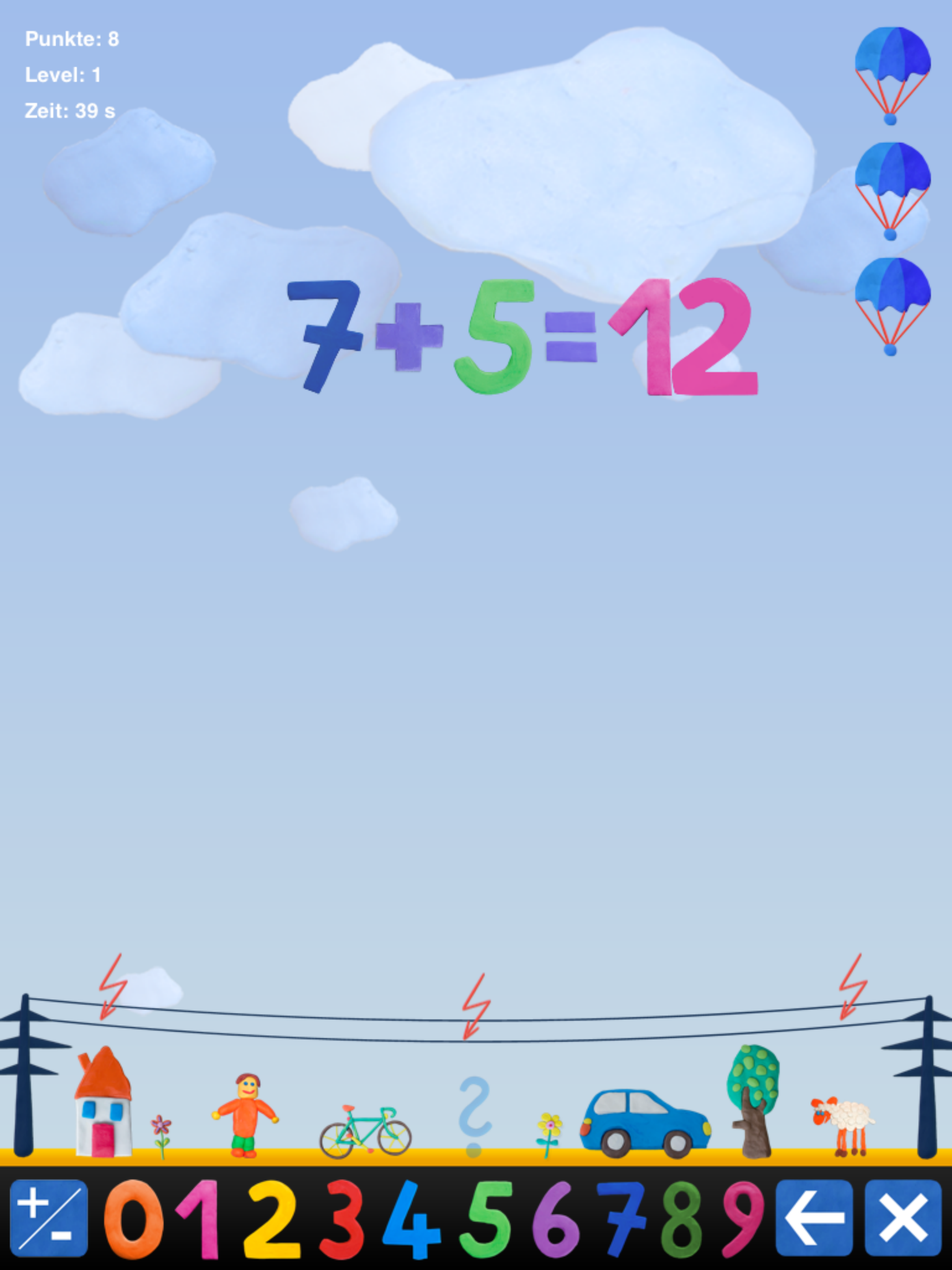

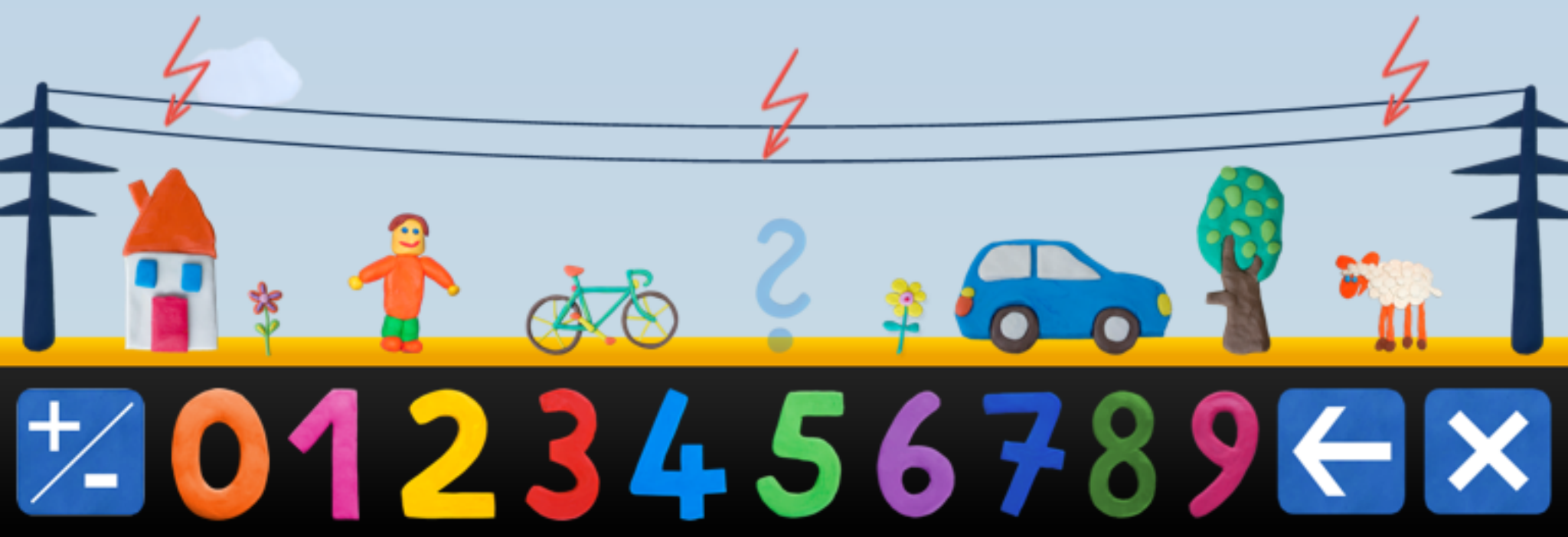

Punkte: 12

Level: 1

Zeit: 66 s

6+3=?

10+8=18

+/- 0 1 2 3 4 5 6 7 8 9 ← ×

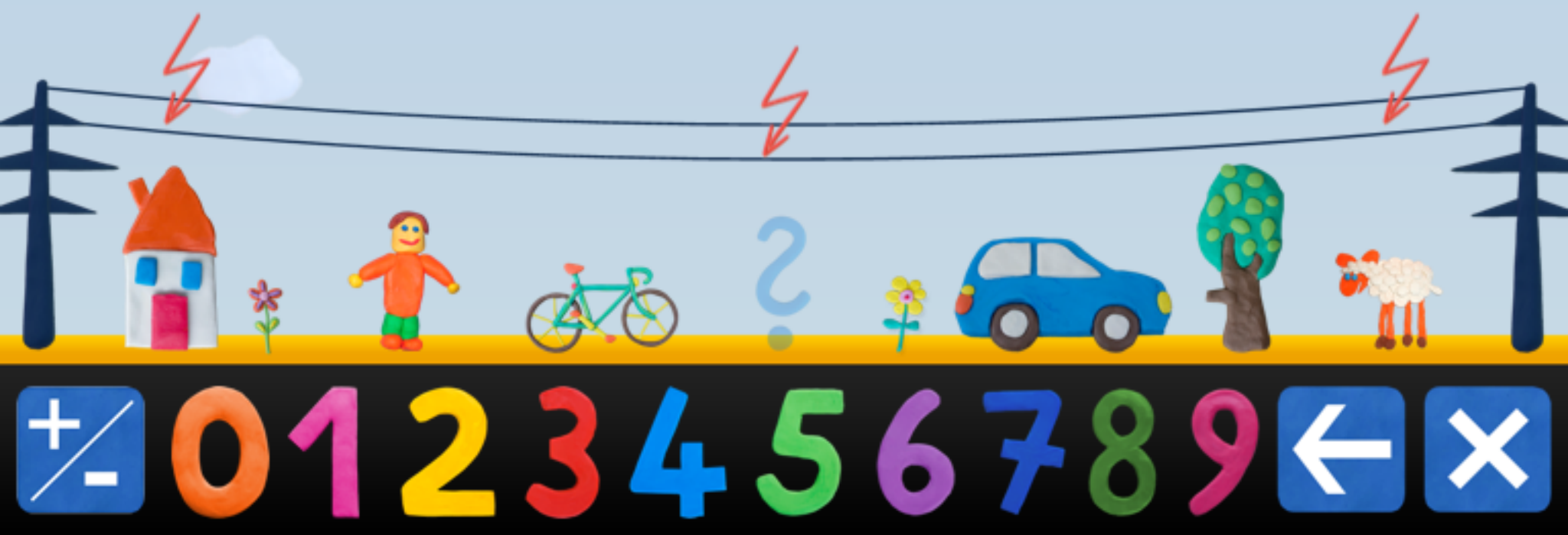

Punkte: 17

Level: 2

Zeit: 87 s

6+2=?

6+4=10

+/- 0 1 2 3 4 5 6 7 8 9

Punkte: 19

Level:

Zeit: 0:

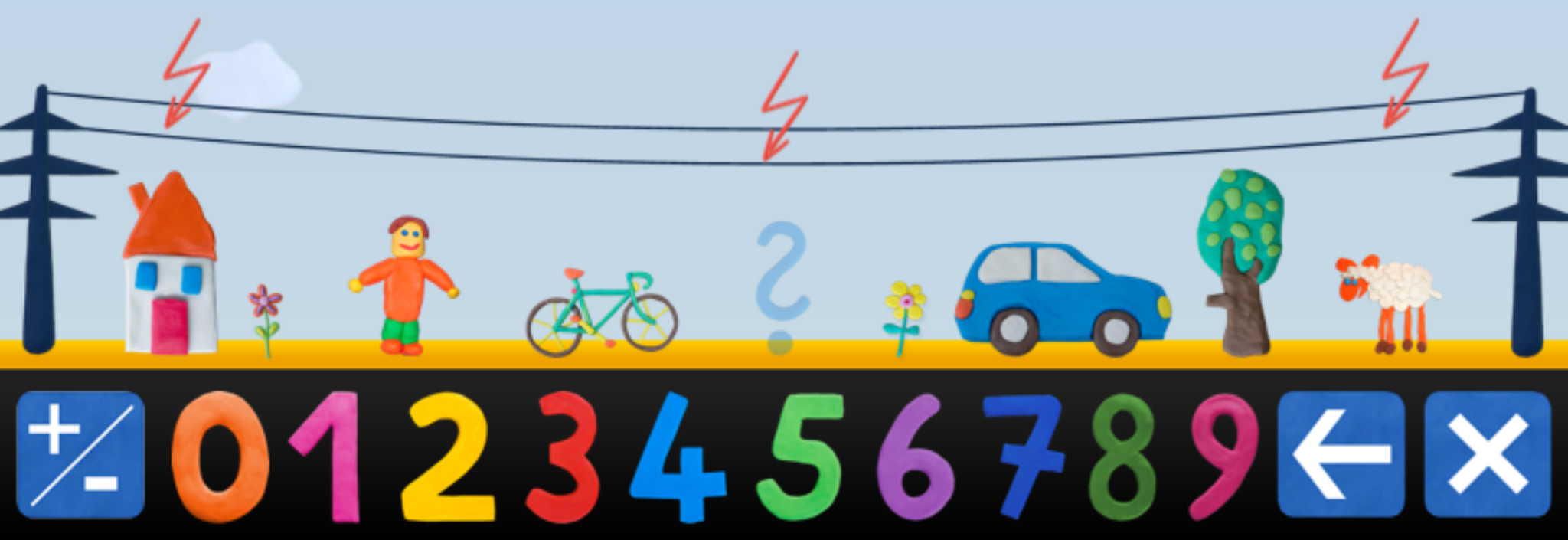

10+1=?

17+5=?

+/- 0 1 2 3 4 5 6 7 8 9 ← ✕

Punkte: 19

Level: 2

Zeit: 104 s

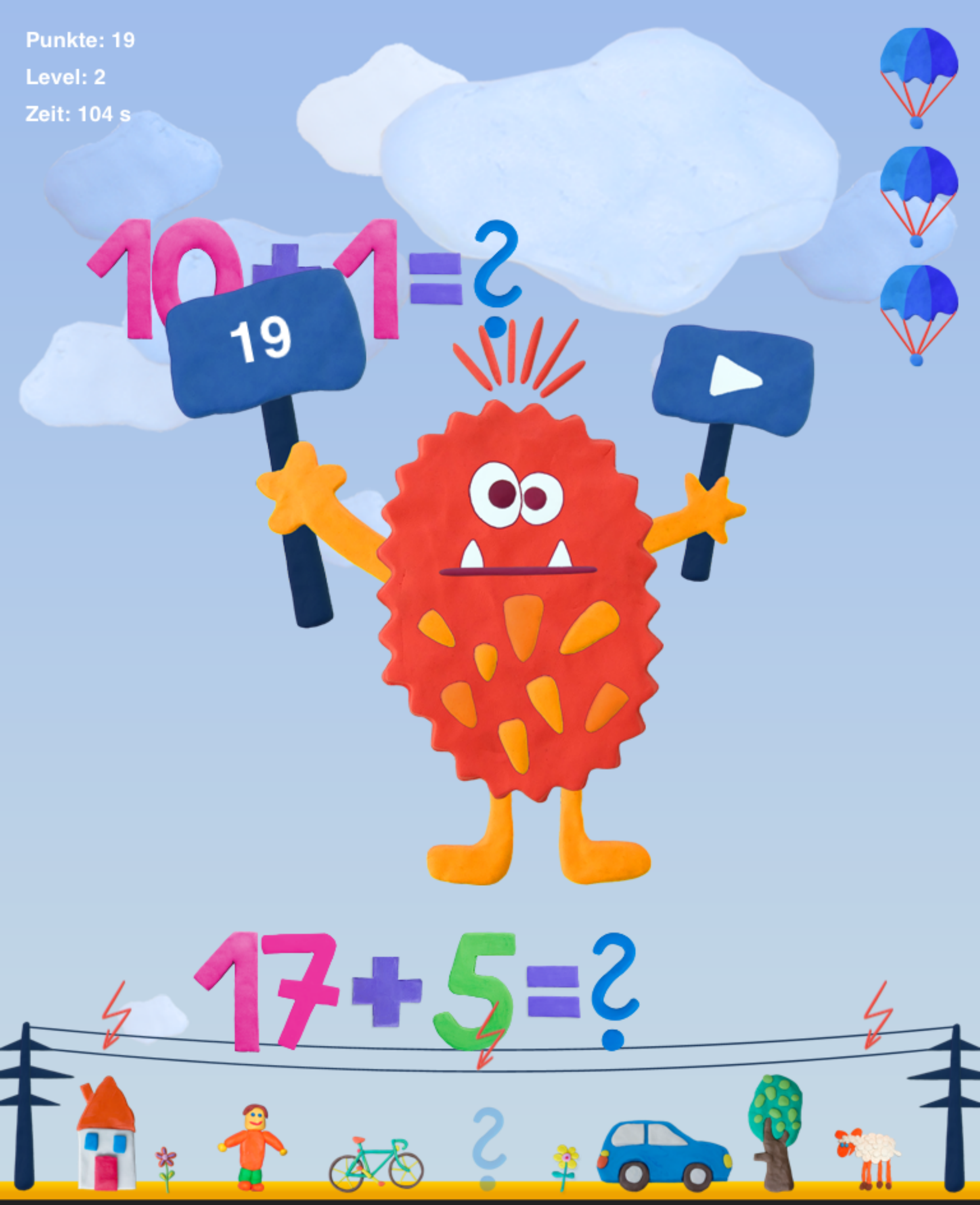

Punkte: 19

Level: 2

Zeit: 104 s

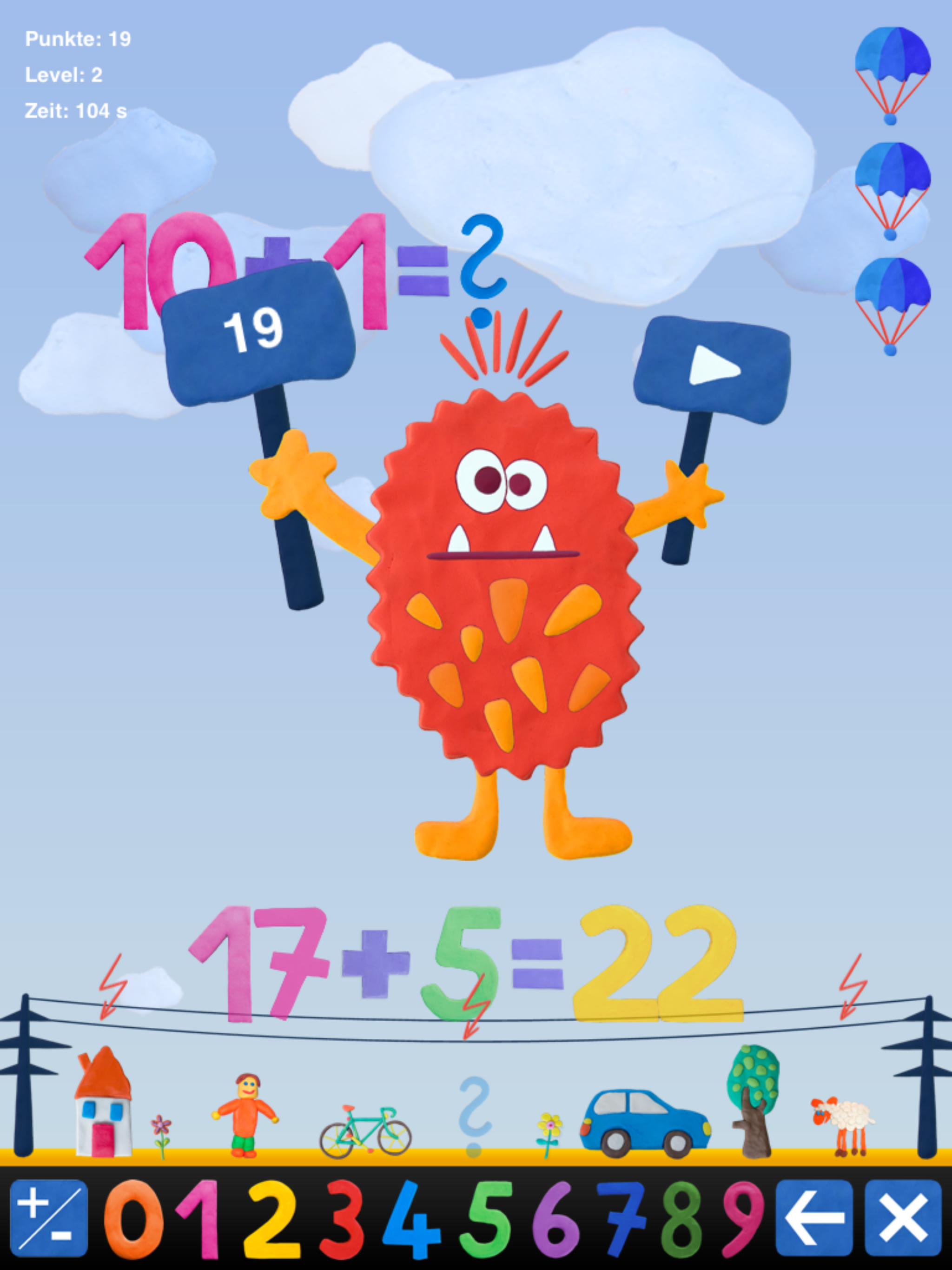

Punkte: 20

Level: 2

Zeit: 49 s

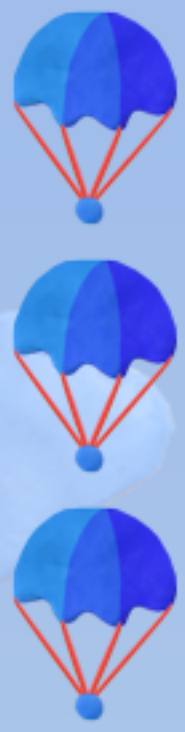

26+64=?

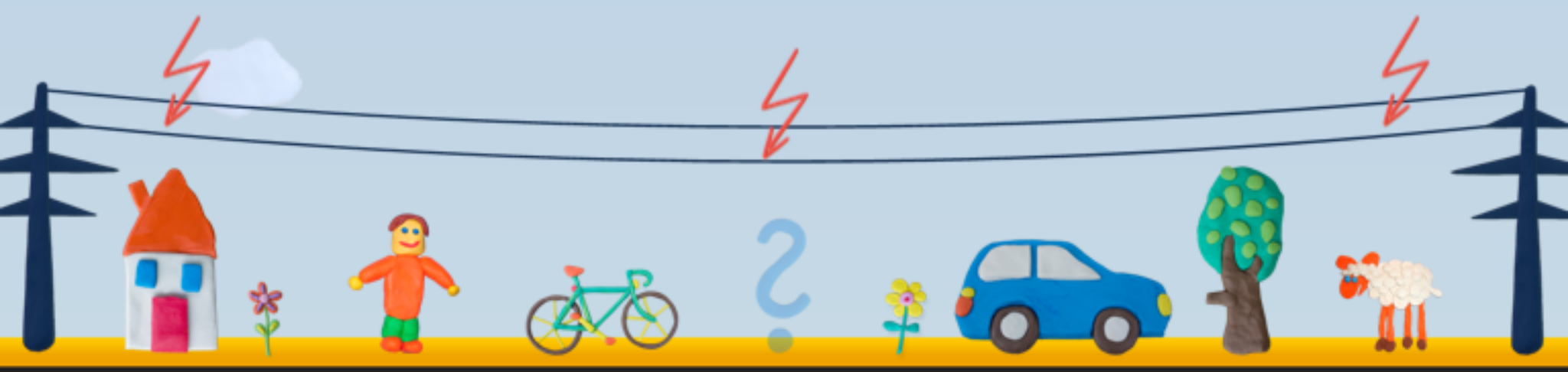

+/- 0 1 2 3 4 5 6 7 8 9 ← ✕

Punkte: 21

Level: 2

Zeit: 54 s

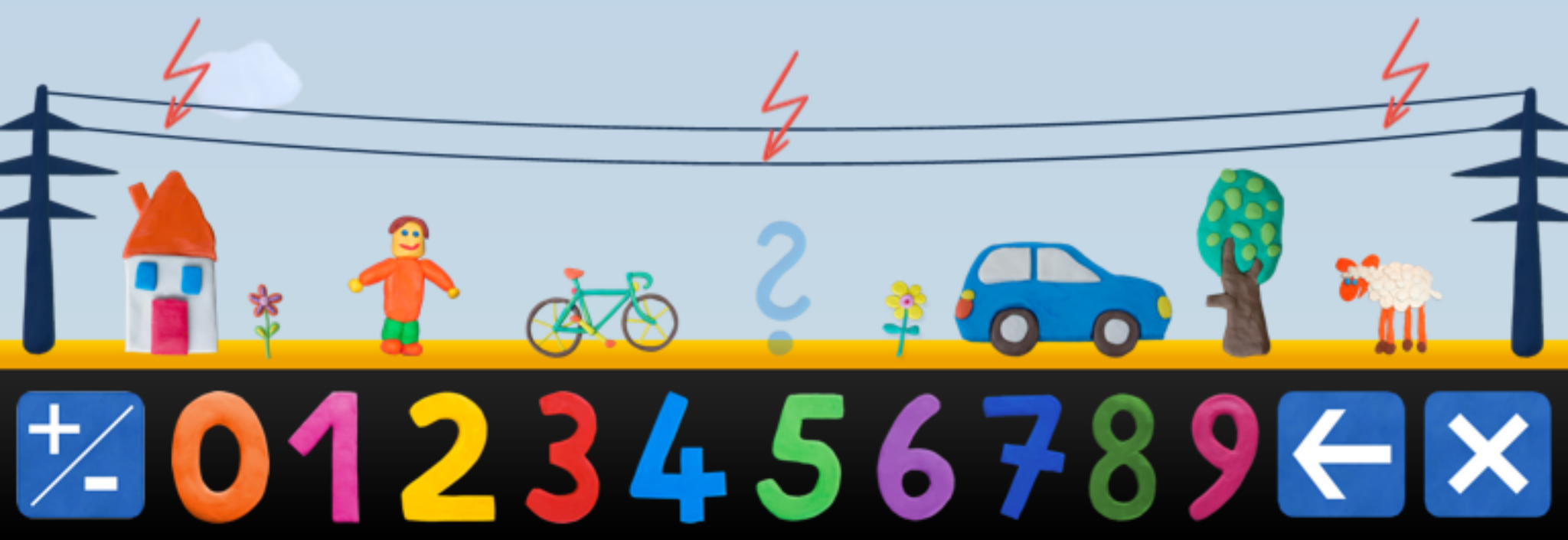

10+36=?

26+64=90

+/-

0 1 2 3 4 5 6 7 8 9

Punkte: 46

Level: 3

Zeit: 122 s

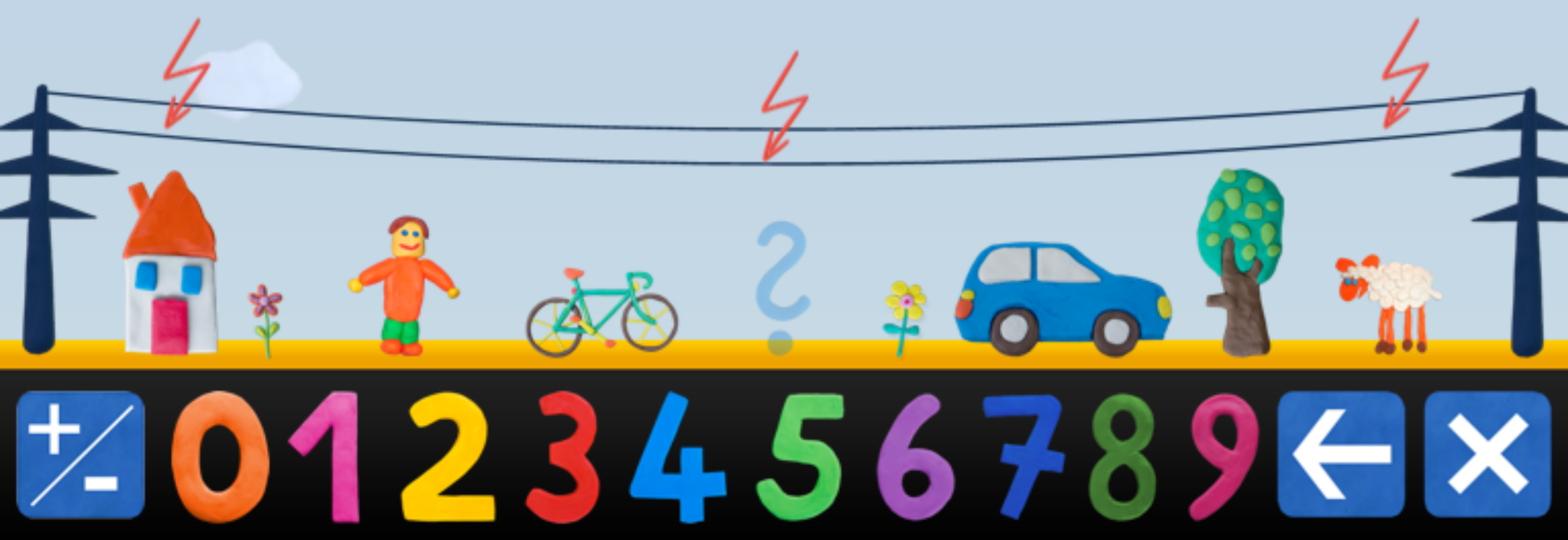

2+2=?

18-11=?

+/- 0 1 2 3 4 5 6 7 8 9 ← ✕

Punkte: 46

Level: 3

Zeit: 124 s

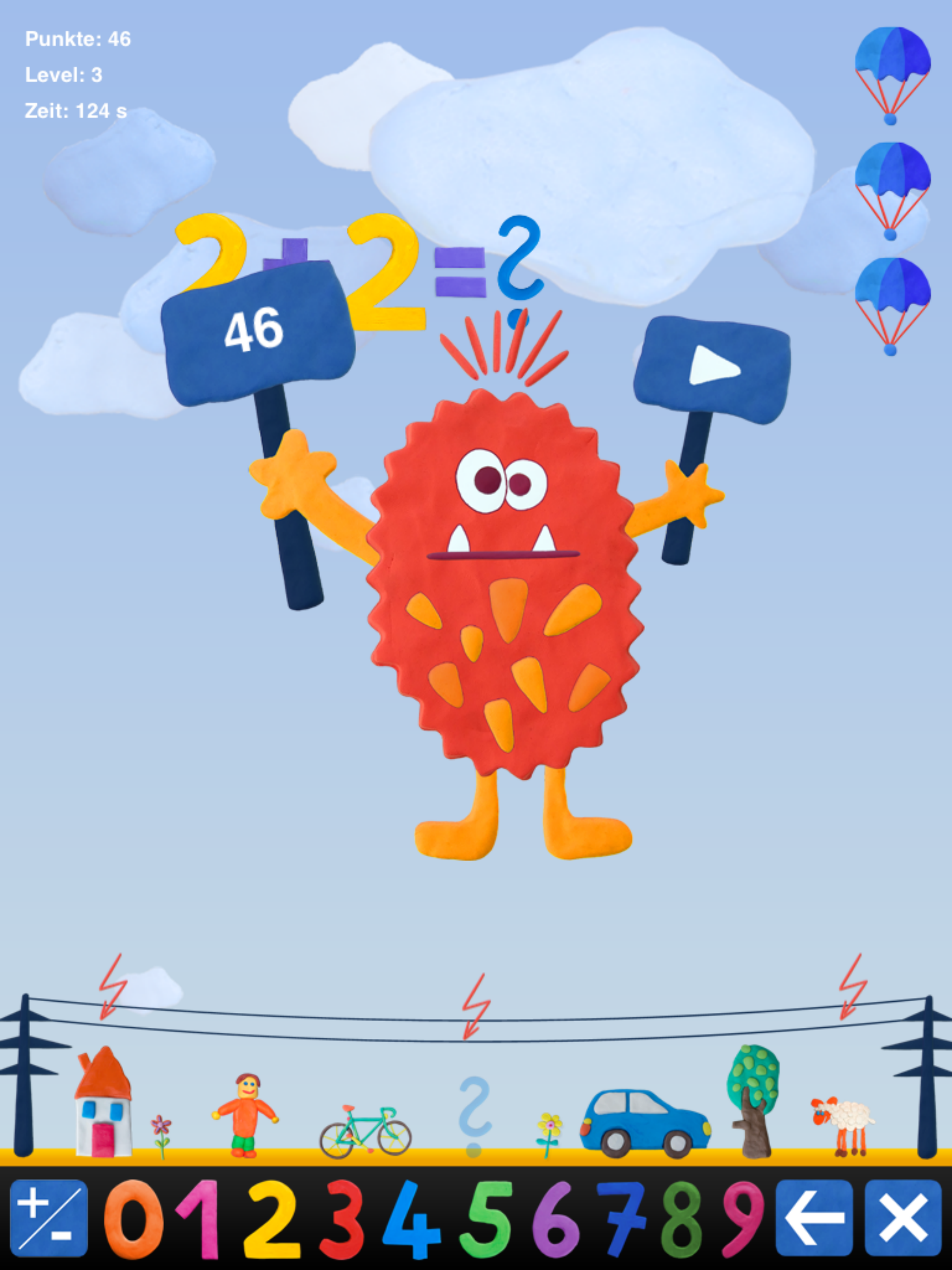

Punkte: 84

Level: 5

Zeit: 221 s

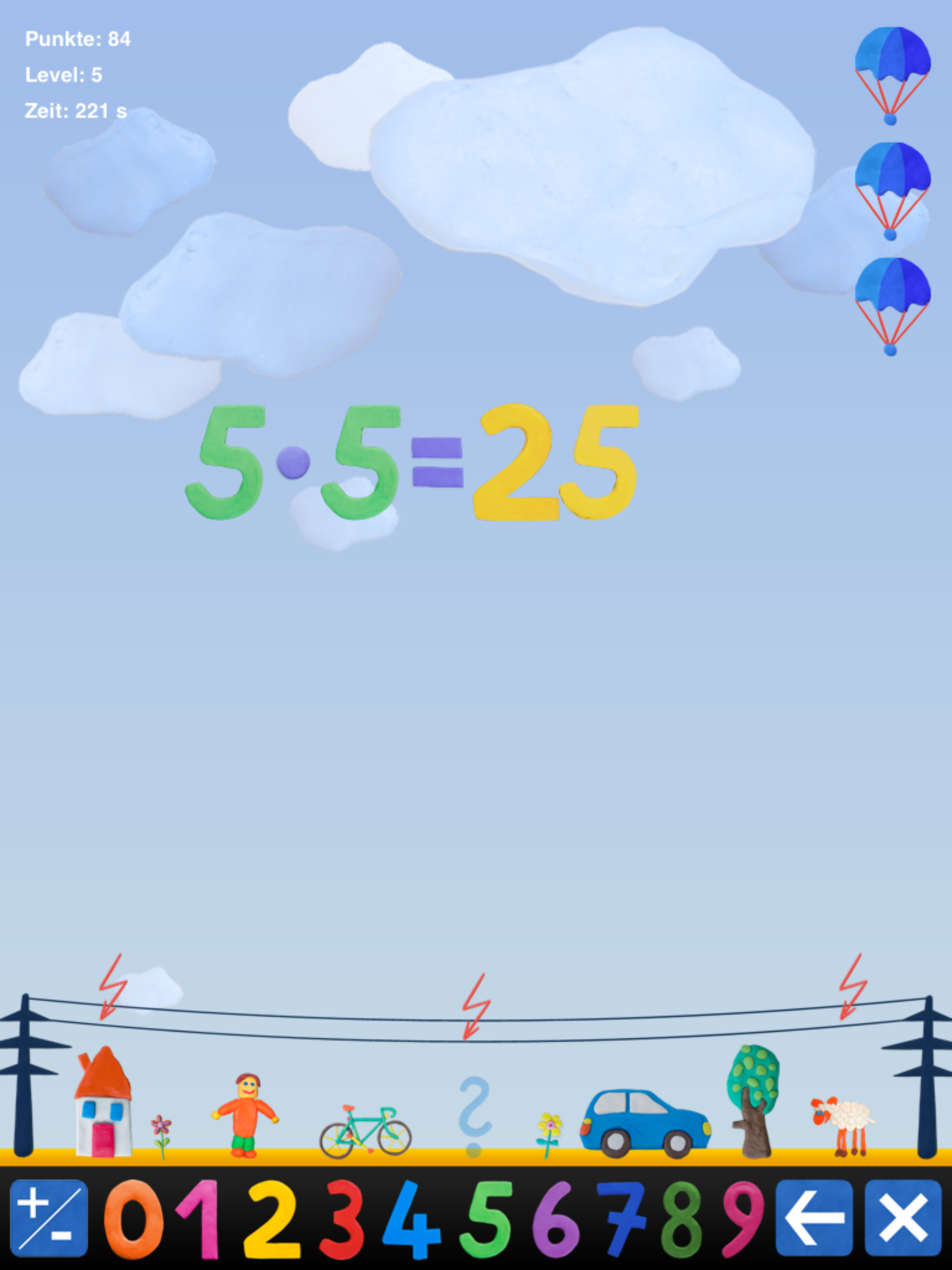

Punkte: 104

Level: 6

Zeit: 285 s

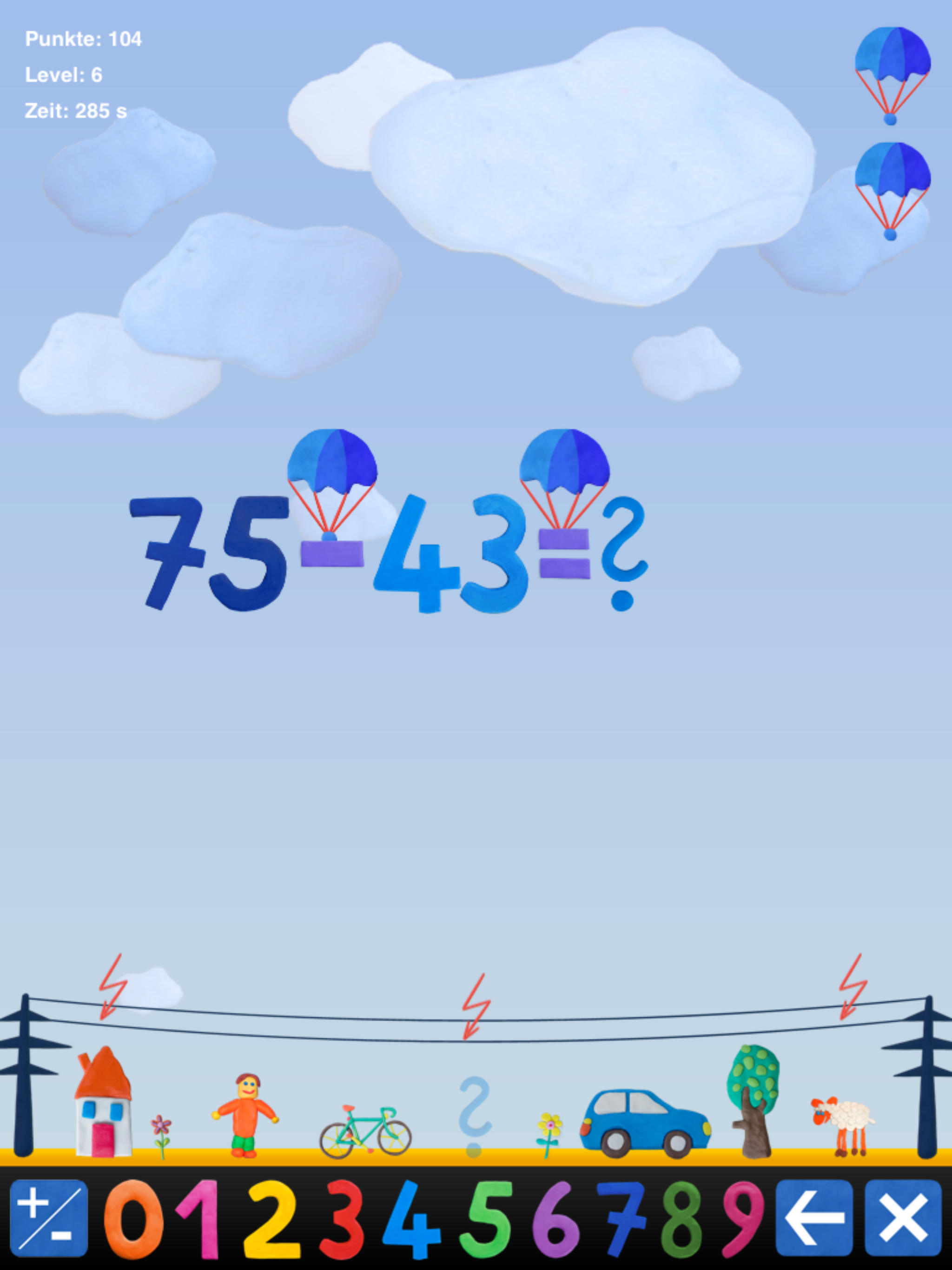

Punkte: 104

Level: 6

Zeit: 295 s

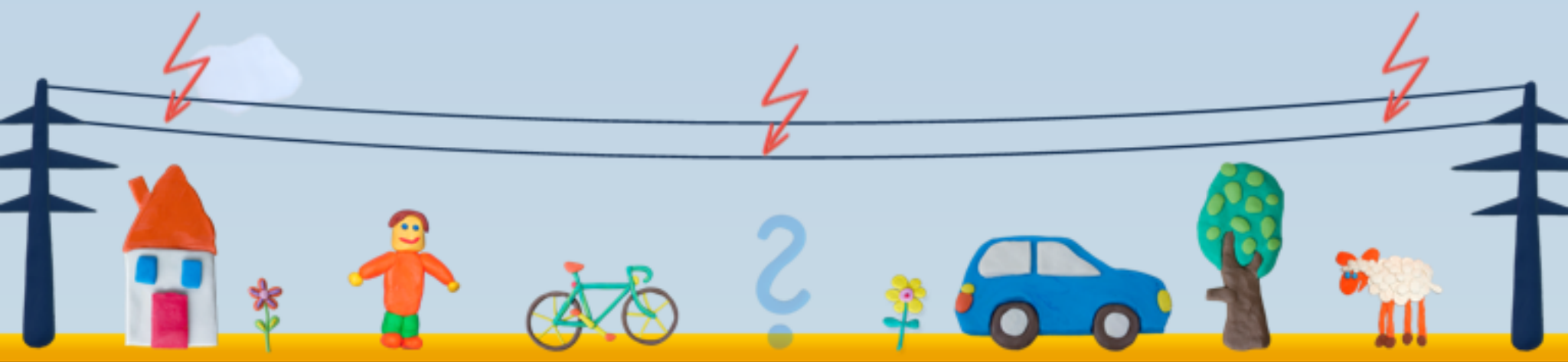

16 − 5 = ?

75 − 43 = ?

+/- 0 1 2 3 4 5 6 7 8 9 ← ✕

Punkte: 105

Level: 6

Zeit: 302 s

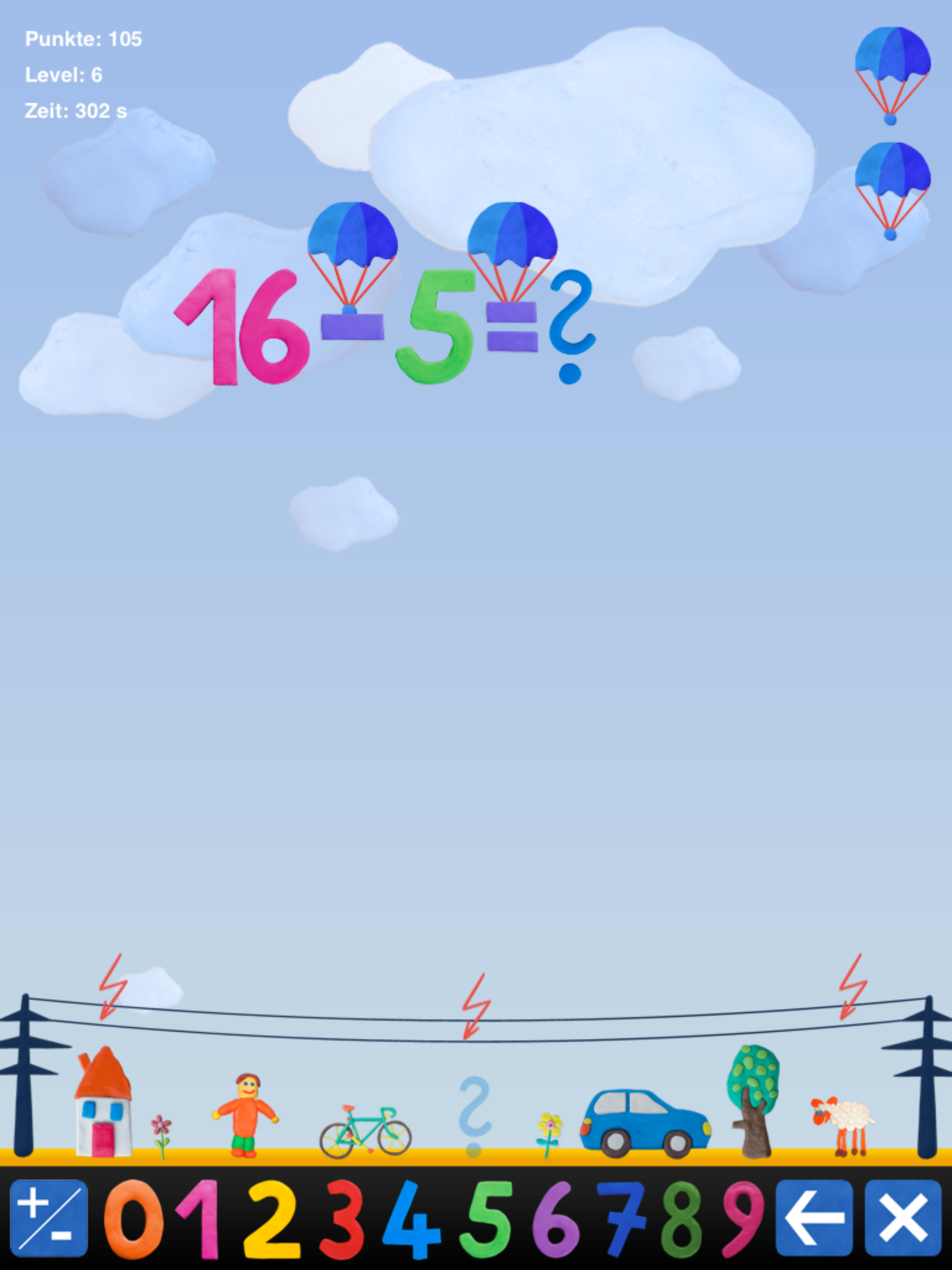

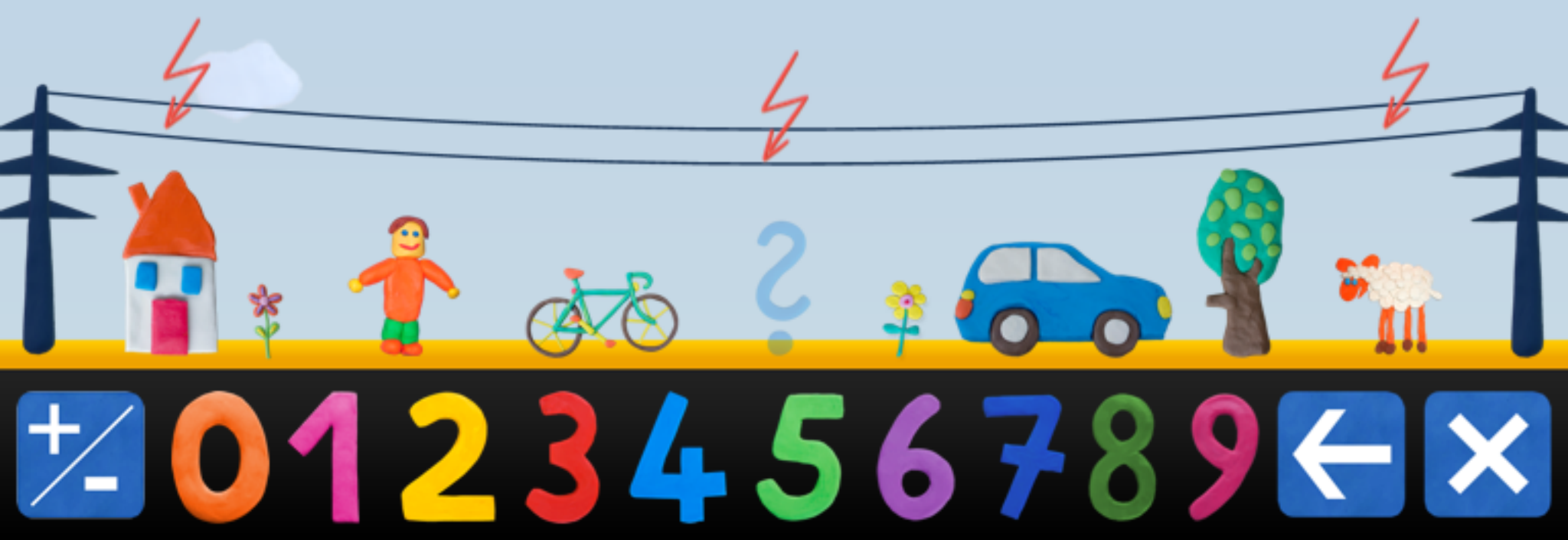

Punkte: 108

Level: 6

Zeit: 320 s

98 - 84 = ?

Punkte: 108

Level: 6

Zeit: 340 s

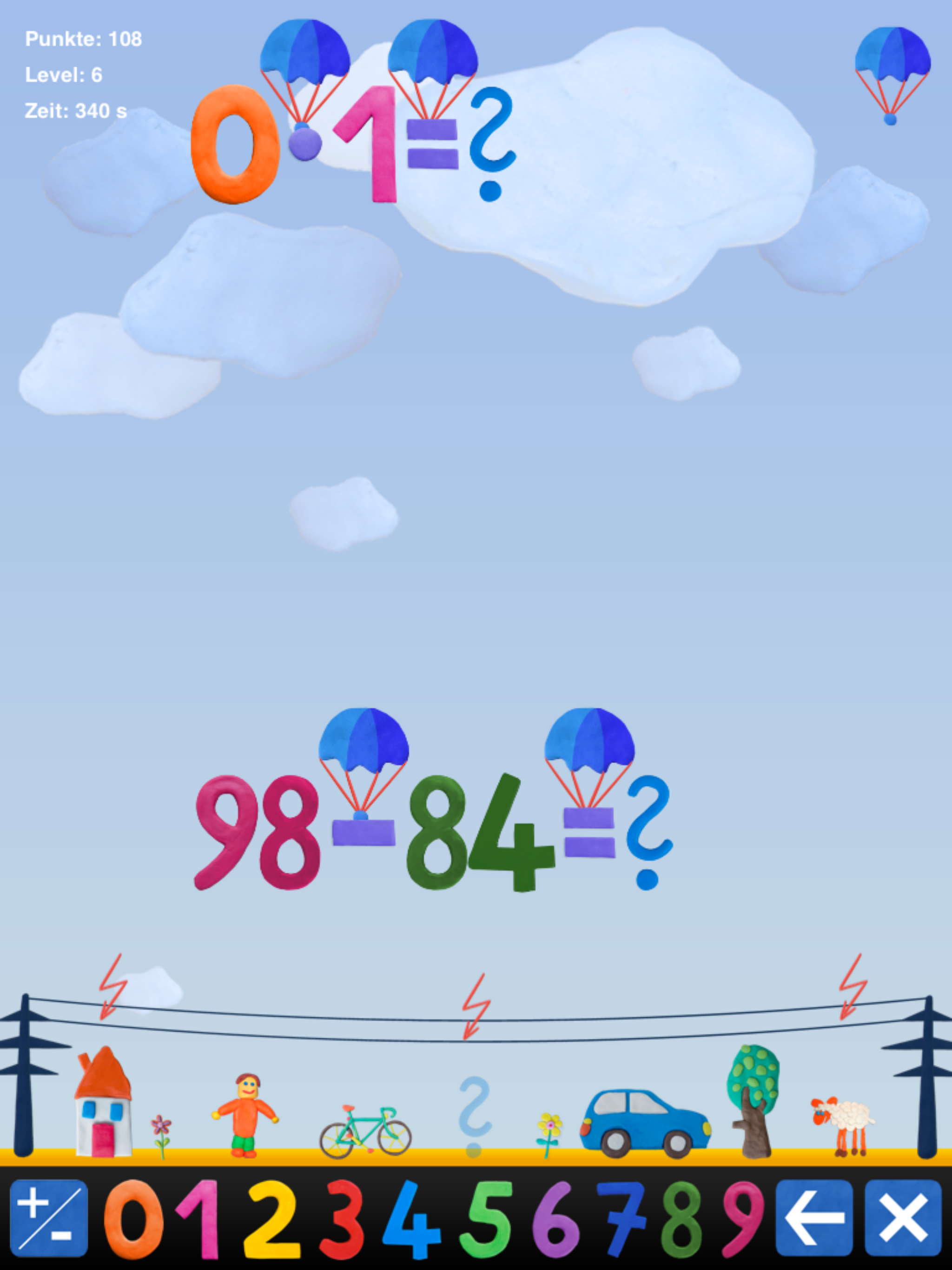

Punkte: 110

Level: 6

Zeit: 359 s

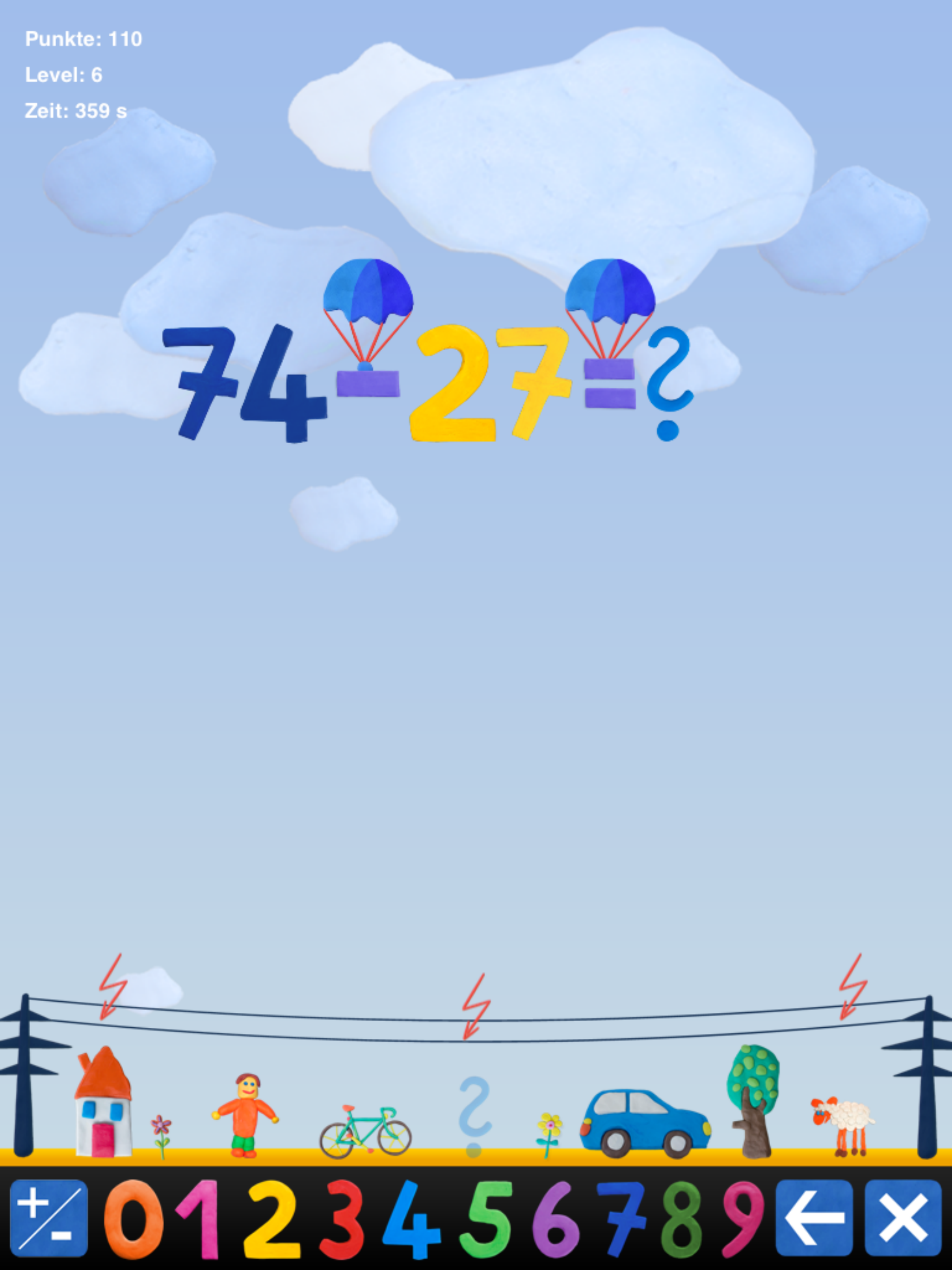

Punkte: 111

Level: 6

Zeit: 378 s

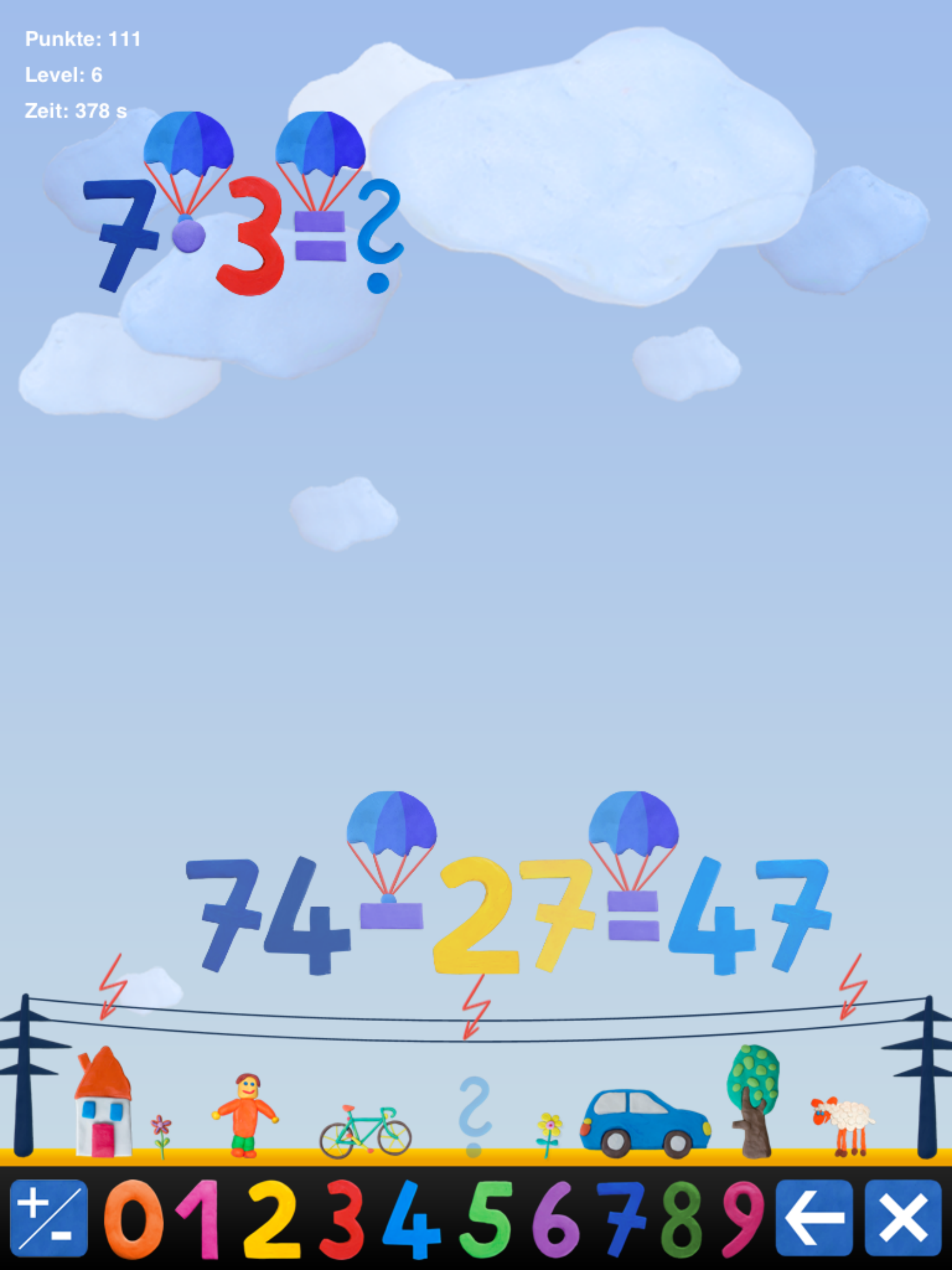

Jetzt spielen

Datum	Highscore
10.12.2013	111
10.12.2013	57
10.12.2013	46
09.12.2013	26
10.12.2013	21
10.12.2013	19

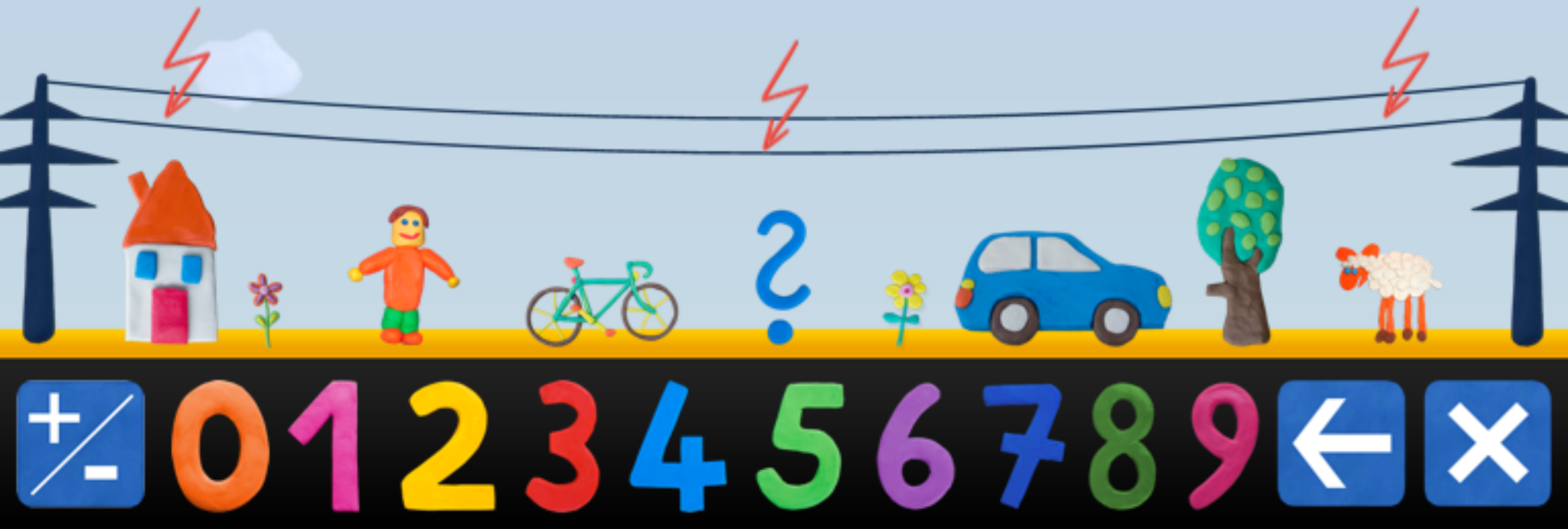

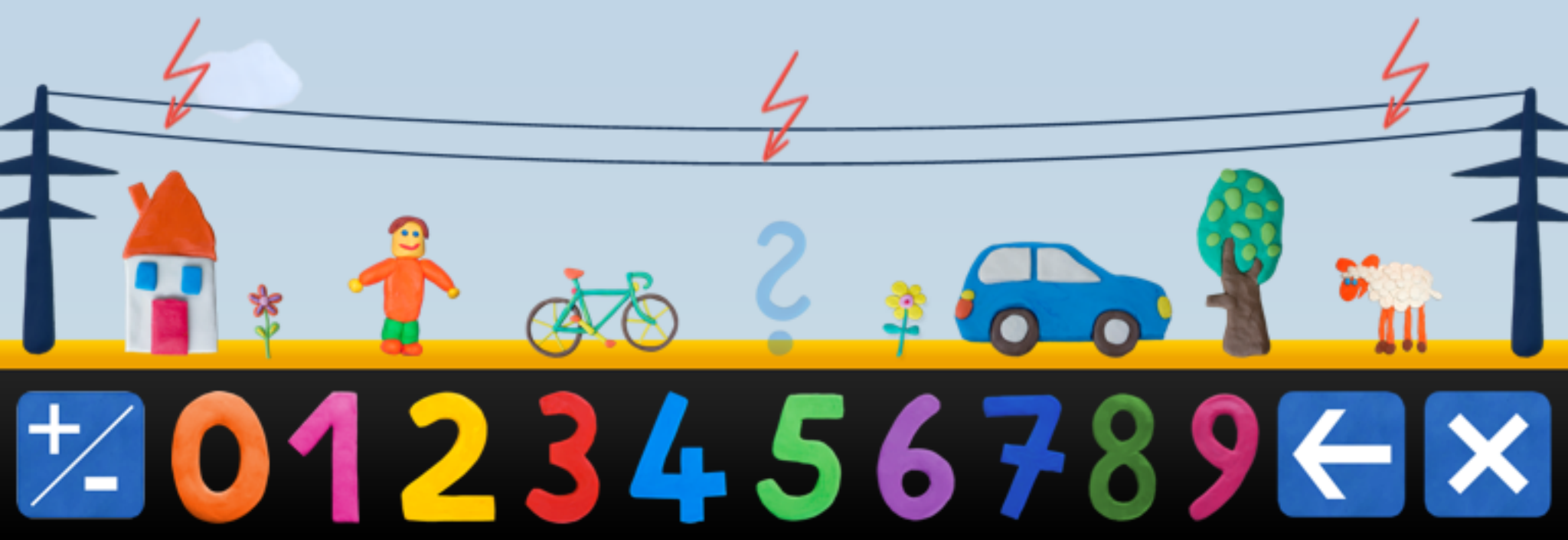

Punkte: 22

Level: 2

Zeit: 53 s

6+74=?

32+2=?

+/- 0 1 2 3 4 5 6 7 8 9 ← ✕

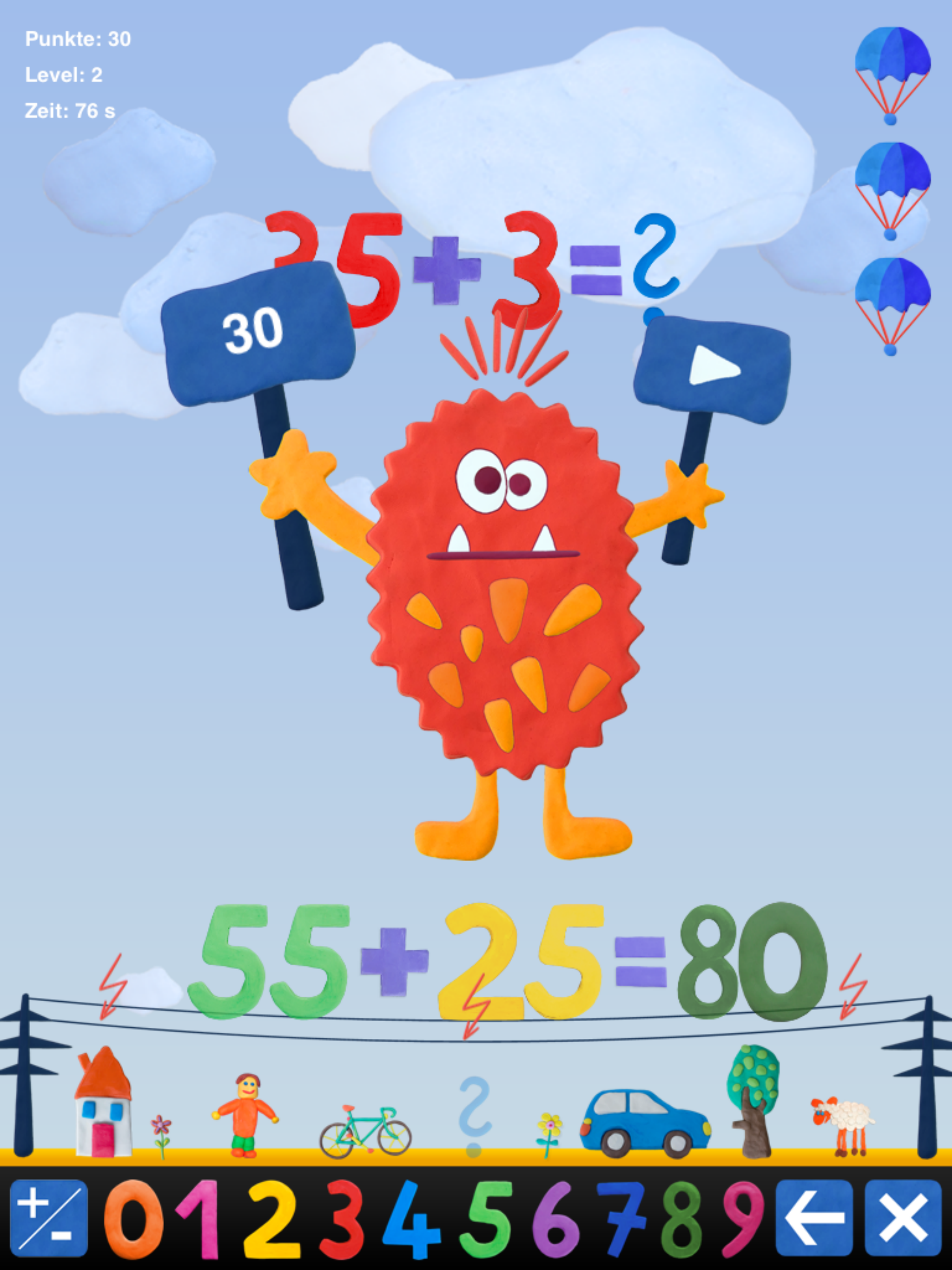

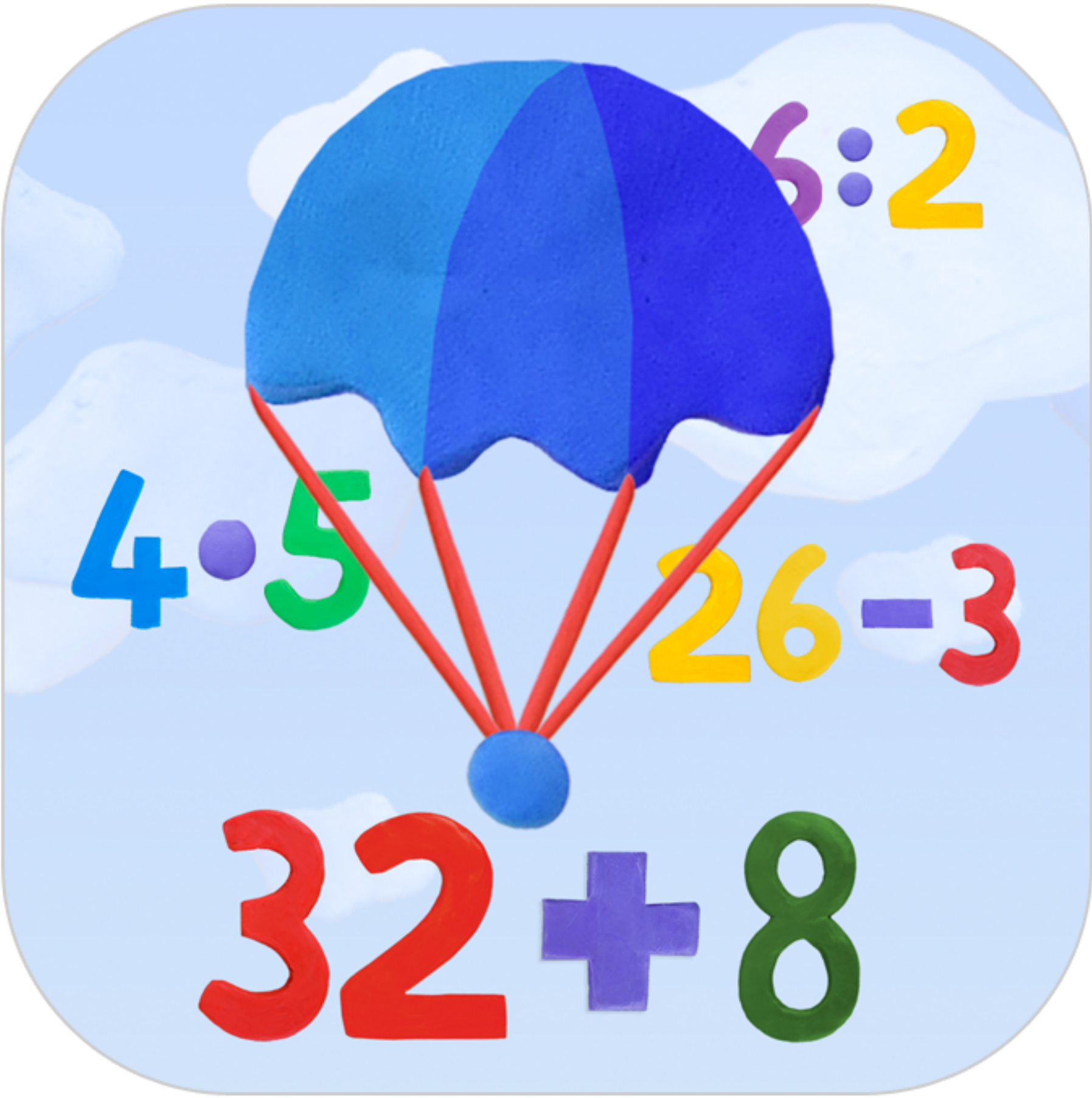

Punkte: 30

Level: 2

Zeit: 76 s

(c) 2012-2014 Planet Bildung GbR